Name: _____ Date: _____

CHAPTER 9 Length

1. Draw a taller building.

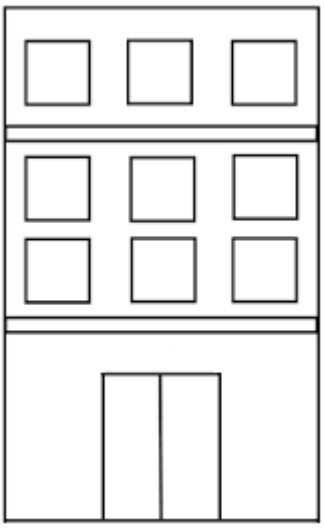

Draw a longer straw.

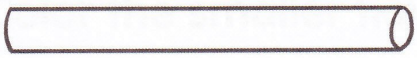

Circle the shorter caterpillar.

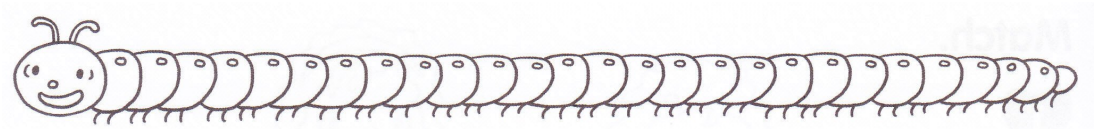

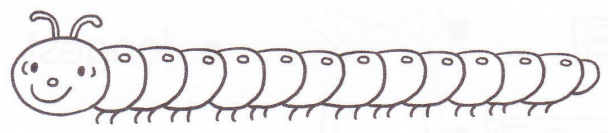

2.

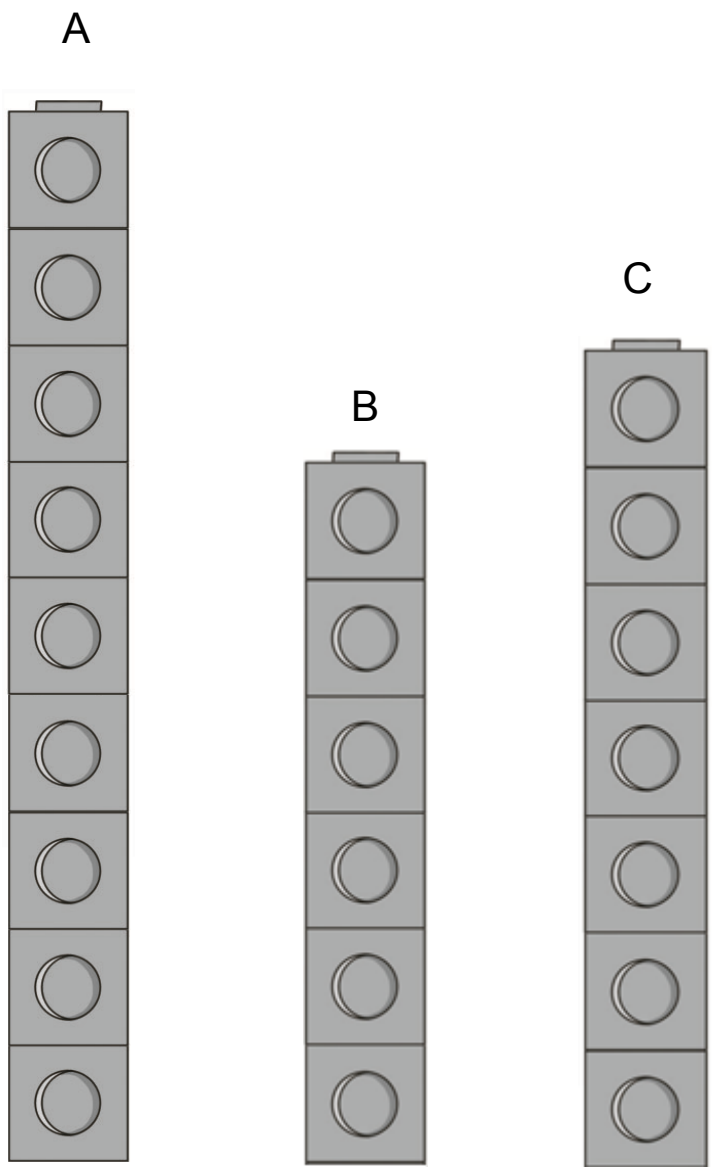

Fill in the blanks.

Tower _____is taller than Tower_____.

3. Measure 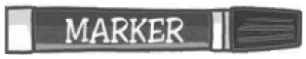

with 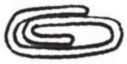 .

Measure 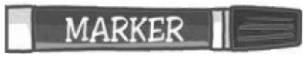

with 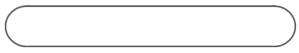 .

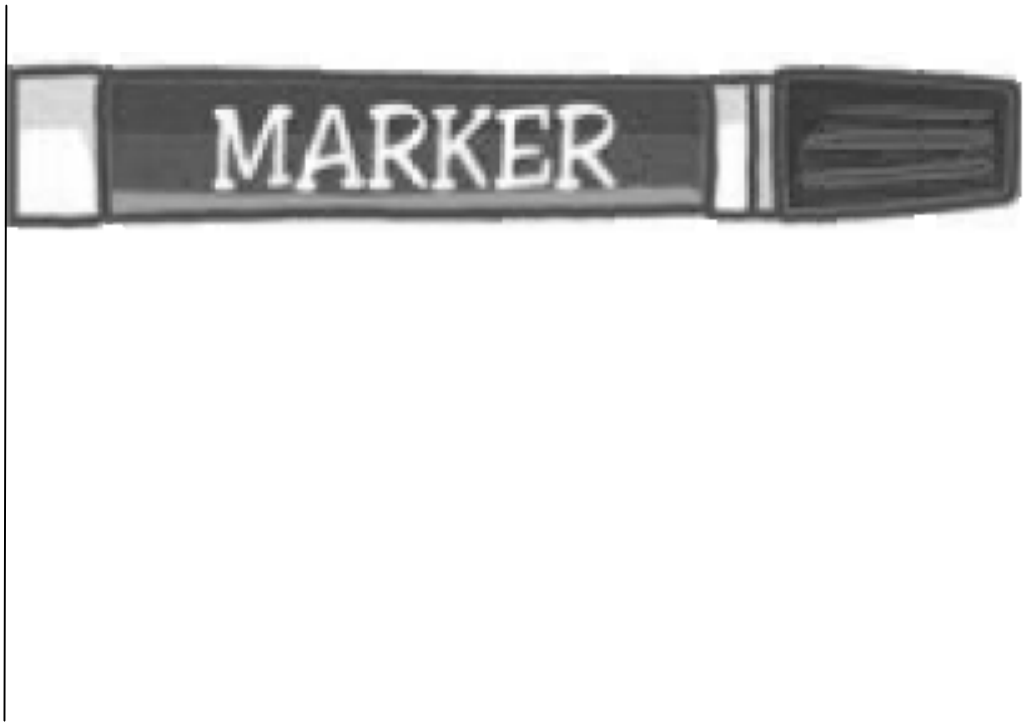

Start Line

The marker is about _____ 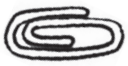 long.

The marker is about _____ 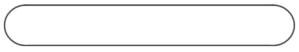 long.

Do you need more 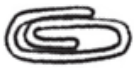 or 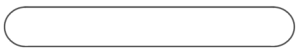 to measure the length of the marker?

_____